UNIVERSITY OF CAMBRIDGE INTERNATIONAL EXAMINATIONS
International General Certificate of Secondary Education

CANDIDATE NAME	

CENTRE NUMBER						CANDIDATE NUMBER				

6111639065

ADDITIONAL MATHEMATICS **0606/12**

Paper 1 **May/June 2013**

2 hours

Candidates answer on the Question Paper.

Additional Materials: Electronic calculator

READ THESE INSTRUCTIONS FIRST

Write your Centre number, candidate number and name on all the work you hand in.
Write in dark blue or black pen.
You may use a pencil for any diagrams or graphs.
Do not use staples, paper clips, highlighters, glue or correction fluid.
DO **NOT** WRITE IN ANY BARCODES.

Answer **all** the questions.
Give non-exact numerical answers correct to 3 significant figures, or 1 decimal place in the case of angles in degrees, unless a different level of accuracy is specified in the question.
The use of an electronic calculator is expected, where appropriate.
You are reminded of the need for clear presentation in your answers.

At the end of the examination, fasten all your work securely together.
The number of marks is given in brackets [ ] at the end of each question or part question.
The total number of marks for this paper is 80.

bestexamhelp.com

This document consists of **17** printed pages and **3** blank pages.

© UCLES 2013

Mathematical Formulae

1. ALGEBRA

Quadratic Equation

For the equation $ax^2 + bx + c = 0$,

$$x = \frac{-b \pm \sqrt{b^2 - 4ac}}{2a}.$$

Binomial Theorem

$$(a + b)^n = a^n + \binom{n}{1}a^{n-1}b + \binom{n}{2}a^{n-2}b^2 + \ldots + \binom{n}{r}a^{n-r}b^r + \ldots + b^n,$$

where n is a positive integer and $\binom{n}{r} = \frac{n!}{(n-r)!r!}$.

2. TRIGONOMETRY

Identities

$$\sin^2 A + \cos^2 A = 1$$

$$\sec^2 A = 1 + \tan^2 A$$

$$\operatorname{cosec}^2 A = 1 + \cot^2 A$$

Formulae for ΔABC

$$\frac{a}{\sin A} = \frac{b}{\sin B} = \frac{c}{\sin C}$$

$$a^2 = b^2 + c^2 - 2bc \cos A$$

$$\Delta = \frac{1}{2}bc \sin A$$

© UCLES 2013

1

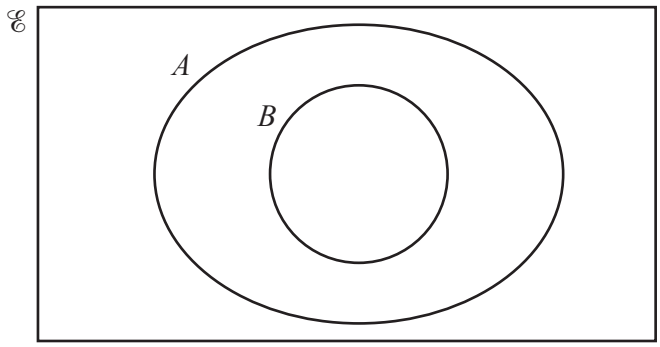

The Venn diagram shows the universal set $\mathscr{E}$, the set A and the set B. Given that $n(B) = 5$, $n(A') = 10$ and $n(\mathscr{E}) = 26$, find

(i) $n(A \cap B)$, [1]

(ii) $n(A)$, [1]

(iii) $n(B' \cap A)$. [1]

For Examiner's Use

For Examiner's Use

2 A 4-digit number is to be formed from the digits 1, 2, 5, 7, 8 and 9. Each digit may only be used once. Find the number of different 4-digit numbers that can be formed if

(i) there are no restrictions, [1]

(ii) the 4-digit numbers are divisible by 5, [2]

(iii) the 4-digit numbers are divisible by 5 and are greater than 7000. [2]

3 Show that $(1 - \cos\theta - \sin\theta)^2 - 2(1 - \sin\theta)(1 - \cos\theta) = 0.$ [3]

For Examiner's Use

4 Find the set of values of k for which the curve $y = 2x^2 + kx + 2k - 6$ lies above the x-axis for all values of x. [4]

For Examiner's Use

5 The line $3x + 4y = 15$ cuts the curve $2xy = 9$ at the points A and B. Find the length of the line AB. [6]

For Examiner's Use

6 The normal to the curve $y + 2 = 3 \tan x$, at the point on the curve where $x = \frac{3\pi}{4}$, cuts the y-axis at the point P. Find the coordinates of P. [6]

For Examiner's Use

For Examiner's Use

7 It is given that $f(x) = 6x^3 - 5x^2 + ax + b$ has a factor of $x + 2$ and leaves a remainder of 27 when divided by $x - 1$.

(i) Show that $b = 40$ and find the value of a. [4]

(ii) Show that $f(x) = (x + 2)(px^2 + qx + r)$, where p, q and r are integers to be found. [2]

(iii) Hence solve $f(x) = 0$. [2]

For Examiner's Use

8 **(a)** Given that the matrix $\mathbf{A} = \begin{pmatrix} 4 & 2 \\ 3 & -5 \end{pmatrix}$, find

(i) $\mathbf{A}^2$, [2]

(ii) $3\mathbf{A} + 4\mathbf{I}$, where $\mathbf{I}$ is the identity matrix. [2]

(b) **(i)** Find the inverse matrix of $\begin{pmatrix} 6 & 1 \\ -9 & 3 \end{pmatrix}$. [2]

For Examiner's Use

(ii) Hence solve the equations

$$6x + y = 5,$$

$$-9x + 3y = \frac{3}{2}.$$ [3]

For Examiner's Use

9 **(i)** Given that n is a positive integer, find the first 3 terms in the expansion of $\left(1 + \frac{1}{2}x\right)^n$ in ascending powers of x. [2]

(ii) Given that the coefficient of x^2 in the expansion of $(1 - x)\left(1 + \frac{1}{2}x\right)^n$ is $\frac{25}{4}$, find the value of n. [5]

10 **(a)** **(i)** Find $\int \sqrt{2x-5}\,\mathrm{d}x$. [2]

For Examiner's Use

(ii) Hence evaluate $\int_{3}^{15} \sqrt{2x-5}\,\mathrm{d}x$. [2]

(b) **(i)** Find $\frac{\mathrm{d}}{\mathrm{d}x}(x^3 \ln x)$. [2]

For Examiner's Use

(ii) Hence find $\int x^2 \ln x \mathrm{d}x$. [3]

11 **(a)** Solve $\cos 2x + 2\sec 2x + 3 = 0$ for $0° \leqslant x \leqslant 360°$. [5]

For Examiner's Use

(b) Solve $2\sin^2\left(y - \frac{\pi}{6}\right) = 1$ for $0 \leqslant y \leqslant \pi$. [4]

For Examiner's Use

12 A particle P moves in a straight line such that, t s after leaving a point O, its velocity $v\,\mathrm{m\,s^{-1}}$ is given by $v = 36t - 3t^2$ for $t \geqslant 0$.

(i) Find the value of t when the velocity of P stops increasing. [2]

(ii) Find the value of t when P comes to instantaneous rest. [2]

(iii) Find the distance of P from O when P is at instantaneous rest. [3]

(iv) Find the speed of P when P is again at O. [4]

For Examiner's Use

BLANK PAGE

BLANK PAGE

BLANK PAGE

Permission to reproduce items where third-party owned material protected by copyright is included has been sought and cleared where possible. Every reasonable effort has been made by the publisher (UCLES) to trace copyright holders, but if any items requiring clearance have unwittingly been included, the publisher will be pleased to make amends at the earliest possible opportunity.

University of Cambridge International Examinations is part of the Cambridge Assessment Group. Cambridge Assessment is the brand name of University of Cambridge Local Examinations Syndicate (UCLES), which is itself a department of the University of Cambridge.

© UCLES 2013