UNIVERSITY OF CAMBRIDGE INTERNATIONAL EXAMINATIONS
International General Certificate of Secondary Education

CANDIDATE NAME	

CENTRE NUMBER						CANDIDATE NUMBER				

* 5 2 0 3 2 7 4 5 6 7 *

MATHEMATICS **0580/21**

Paper 2 (Extended) **October/November 2012**

1 hour 30 minutes

Candidates answer on the Question Paper.

Additional Materials: Electronic calculator, Mathematical tables (optional), Geometrical instruments, Tracing paper (optional)

READ THESE INSTRUCTIONS FIRST

Write your Centre number, candidate number and name on all the work you hand in.
Write in dark blue or black pen.
You may use a pencil for any diagrams or graphs.
Do not use staples, paper clips, highlighters, glue or correction fluid.
DO **NOT** WRITE IN ANY BARCODES.

Answer **all** questions.
If working is needed for any question it must be shown below that question.
Electronic calculators should be used.
If the degree of accuracy is not specified in the question, and if the answer is not exact, give the answer to three significant figures. Give answers in degrees to one decimal place.
For π, use either your calculator value or 3.142.

At the end of the examination, fasten all your work securely together.
The number of marks is given in brackets [ ] at the end of each question or part question.
The total of the marks for this paper is 70.

bestexamhelp.com

This document consists of **12** printed pages.

© UCLES 2012

For Examiner's Use

1 On a mountain, the temperature decreases by 6.5 °C for every 1000 metres increase in height. At 2000 metres the temperature is 10 °C.

Find the temperature at 6000 metres.

Answer ..... °C [2]

---

2 Use your calculator to find the value of

$$\frac{8.1^2 + 6.2^2 - 4.3^2}{2 \times 8.1 \times 6.2}.$$

Answer ..... [2]

3

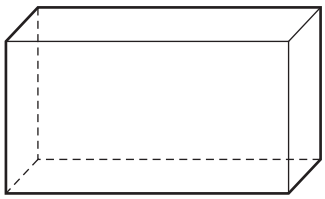

(a) The diagram shows a cuboid.

How many planes of symmetry does this cuboid have?

Answer(a) ..... [1]

(b)

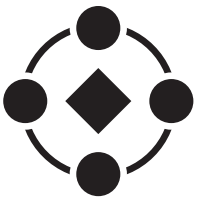

Write down the order of rotational symmetry for the following diagram.

Answer(b) ..... [1]

For Examiner's Use

4 Write down all your working to show that the following statement is correct.

$$\frac{1+\frac{8}{9}}{2+\frac{1}{2}} = \frac{34}{45}$$

Answer

[2]

5 Simplify the expression.

$$(a^{\frac{1}{2}} - b^{\frac{1}{2}})(a^{\frac{1}{2}} + b^{\frac{1}{2}})$$

Answer ..... [2]

6

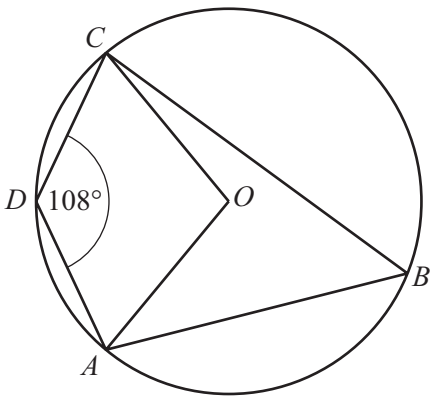

NOT TO SCALE

A, *B*, *C* and *D* lie on a circle centre *O*. Angle *ADC* = 108°.

Work out the obtuse angle *AOC*.

Answer Angle *AOC* = ... [2]

For Examiner's Use

7 The train fare from Bangkok to Chiang Mai is 768 baht.
The exchange rate is £1 = 48 baht.

Calculate the train fare in pounds (£).

Answer £ ..... [2]

---

8 Acri invested $500 for 3 years at a rate of 2.8% per year compound interest.

Calculate the final amount he has after 3 years.

Answer $ ..... [3]

---

9 Solve the inequality.

$$\frac{2x-3}{5} - \frac{x}{3} \leqslant 2$$

Answer ..... [3]

For Examiner's Use

10 A large water bottle holds 25 litres of water correct to the nearest litre.
A drinking glass holds 0.3 litres correct to the nearest 0.1 litre.

Calculate the lower bound for the number of glasses of water which can be filled from the bottle.

Answer ..... [3]

---

11 The electrical resistance, R, of a length of cylindrical wire varies inversely as the square of the diameter, d, of the wire.
$R = 10$ when $d = 2$.

Find R when $d = 4$.

Answer $R =$ ..... [3]

12

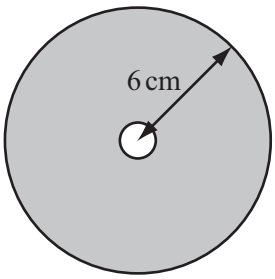

NOT TO SCALE

The diagram shows a circular disc with radius 6 cm.
In the centre of the disc there is a circular hole with radius 0.5 cm.

Calculate the area of the shaded section.

Answer ..... cm^2 [3]

For Examiner's Use

13 Find the matrix which represents the combined transformation of a reflection in the x axis **followed by** a reflection in the line $y = x$.

Answer $\begin{pmatrix} & \\ & \end{pmatrix}$ [3]

14

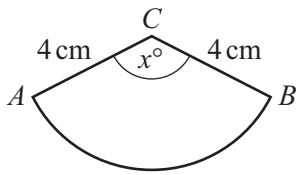

NOT TO SCALE

ABC is a sector of a circle, radius 4 cm and centre C.
The length of the arc AB is 8 cm and angle $ACB = x°$.

Calculate the value of x.

Answer $x =$ ..... [3]

For Examiner's Use

15

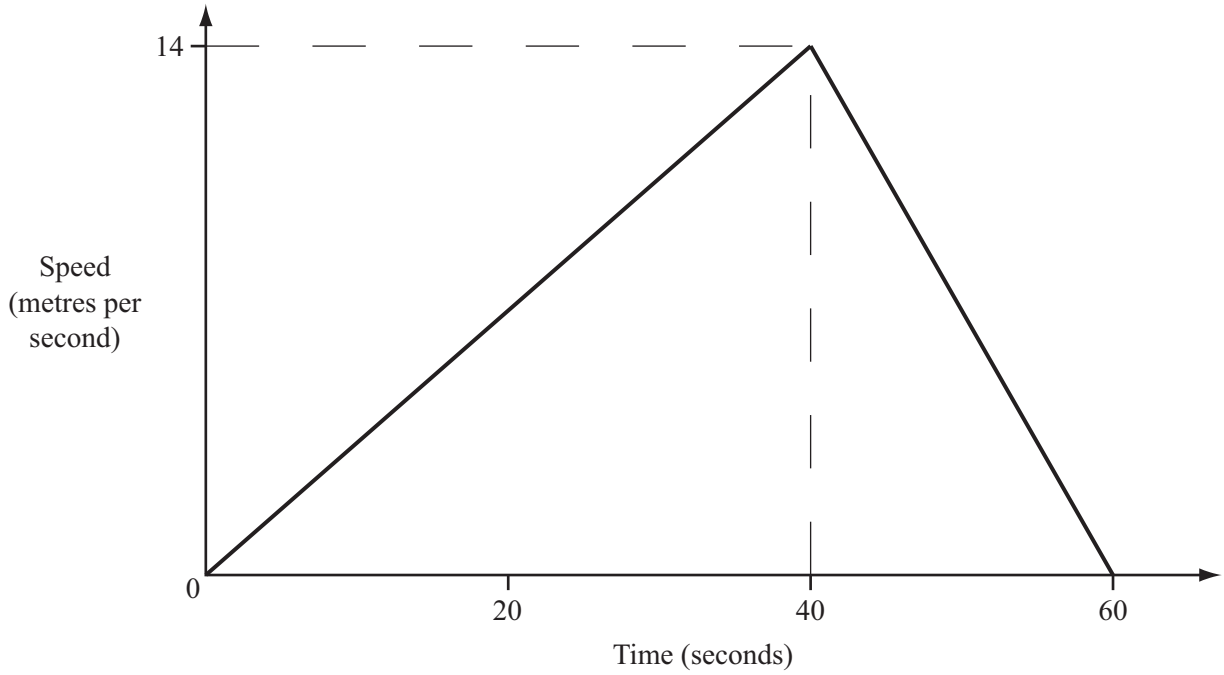

The diagram shows the speed-time graph of a bus journey between two bus stops.
Hamid runs at a constant speed of 4 m/s along the bus route.
He passes the bus as it leaves the first bus stop.
The bus arrives at the second bus stop after 60 seconds.

How many metres from the bus is Hamid at this time?

Answer ..... m [3]

---

16 Rearrange the formula $y = \dfrac{x+2}{x-4}$ to make x the subject.

Answer $x =$ ..... [4]

17

For Examiner's Use

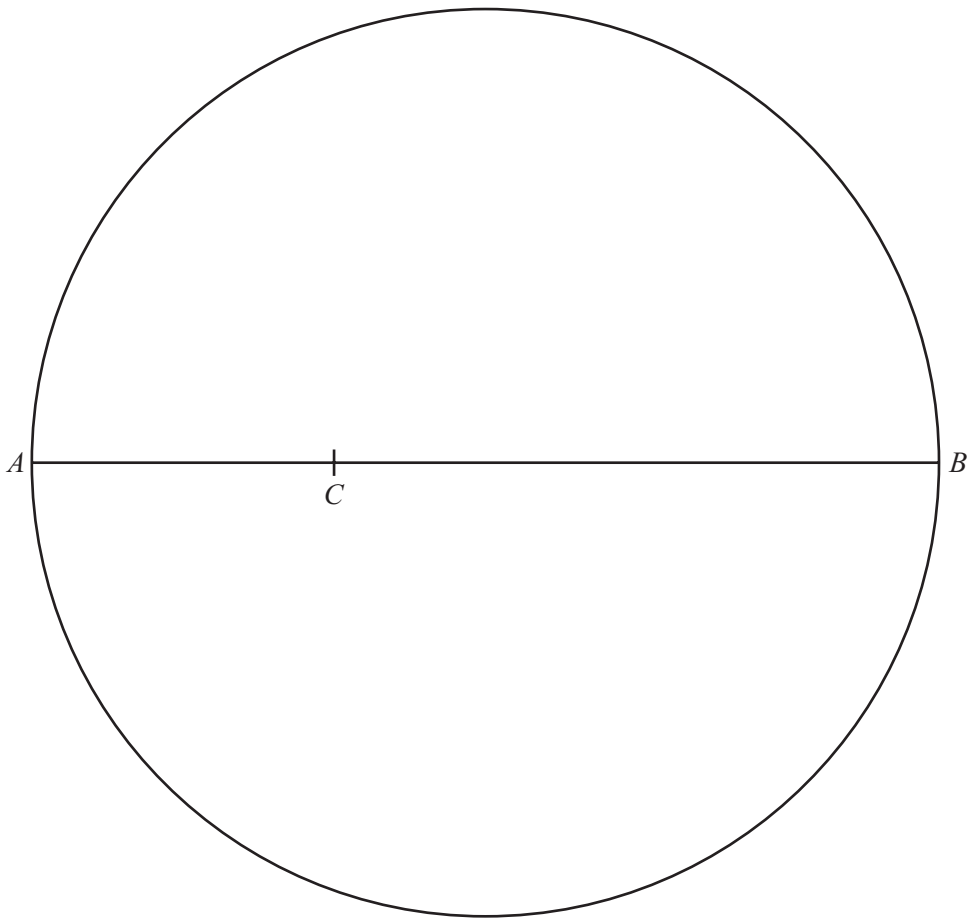

AB is the diameter of a circle.
C is a point on *AB* such that $AC = 4$ cm.

(a) **Using a straight edge and compasses only**, construct

(i) the locus of points which are equidistant from *A* and from *B*, [2]

(ii) the locus of points which are 4 cm from *C*. [1]

(b) Shade the region in the diagram which is

- nearer to *B* than to *A*

and

- less than 4 cm from *C*. [1]

For Examiner's Use

18 Lauris records the mass and grade of 300 eggs. The table shows the results.

Mass (x grams)	$30 < x \leqslant 40$	$40 < x \leqslant 50$	$50 < x \leqslant 60$	$60 < x \leqslant 70$	$70 < x \leqslant 80$	$80 < x \leqslant 90$
Frequency	15	48	72	81	54	30
Grade	small		medium	large	very large	

(a) Find the probability that an egg chosen at random is graded very large.

Answer(a) ..... [1]

(b)

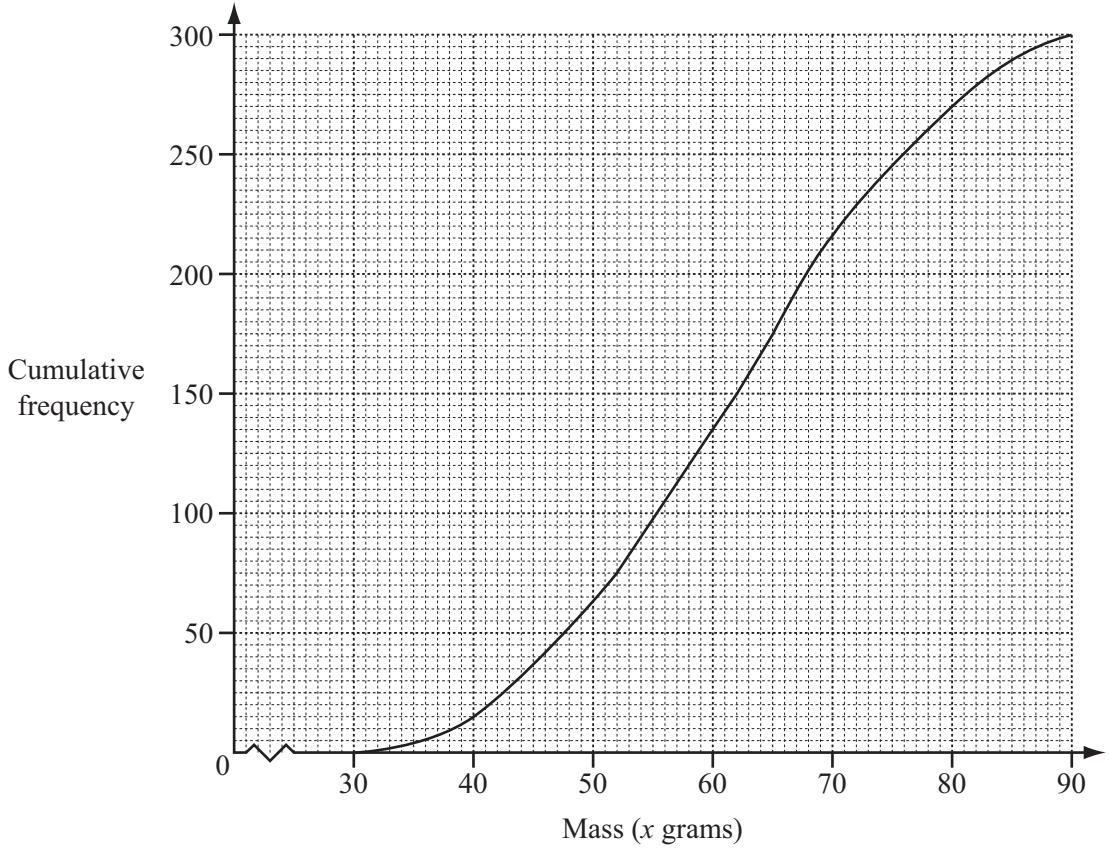

The cumulative frequency diagram shows the results from the table.

Use the cumulative frequency diagram to find

(i) the median,

Answer(b)(i) ..... g [1]

(ii) the lower quartile,

Answer(b)(ii) ..... g [1]

(iii) the inter-quartile range,

Answer(b)(iii) ..... g [1]

(iv) the number of eggs with a mass greater than 65 grams.

Answer(b)(iv) ..... [2]

19

For Examiner's Use

$$\mathbf{M} = \begin{pmatrix} 5 & -4 \\ 2 & 3 \end{pmatrix}$$

Find

(a) $\mathbf{M}^2$,

Answer(a) $\begin{pmatrix} \quad & \quad \\ \quad & \quad \end{pmatrix}$ [2]

(b) $2\mathbf{M}$,

Answer(b) $\begin{pmatrix} \quad & \quad \\ \quad & \quad \end{pmatrix}$ [1]

(c) $|\mathbf{M}|$, the determinant of $\mathbf{M}$,

Answer(c) ..... [1]

(d) $\mathbf{M}^{-1}$.

Answer(d) $\begin{pmatrix} \quad & \quad \\ \quad & \quad \end{pmatrix}$ [2]

For Examiner's Use

20 $f(x) = 4(x + 1)$ $g(x) = \frac{x^3}{2} - 1$

(a) Write down the value of x when $f^{-1}(x) = 2$.

Answer(a) x = ... [1]

(b) Find $fg(x)$. Give your answer in its simplest form.

Answer(b) $fg(x)$= ..... [2]

(c) Find $g^{-1}(x)$.

Answer(c) $g^{-1}(x)$ = ... [3]

Question 21 is printed on the next page.

21

For Examiner's Use

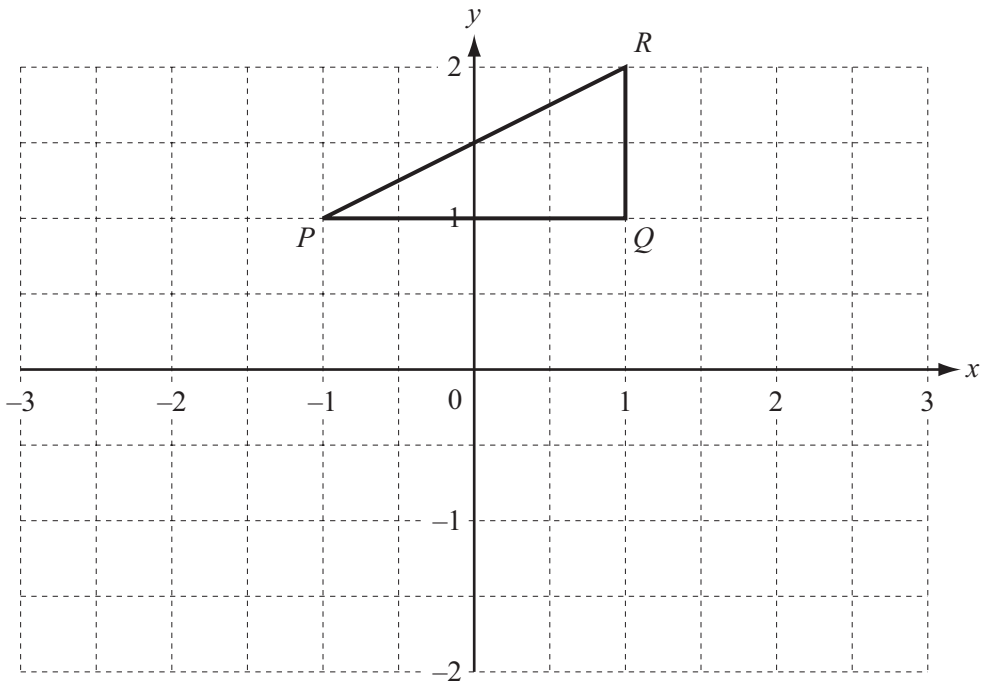

The triangle PQR has co-ordinates $P(-1, 1)$, $Q(1, 1)$ and $R(1, 2)$.

(a) Rotate triangle PQR by 90° clockwise about (0, 0).
Label your image $P'Q'R'$. [2]

(b) Reflect **your triangle** $P'Q'R'$ in the line $y = -x$.
Label your image $P''Q''R''$. [2]

(c) Describe fully the **single** transformation which maps triangle PQR onto triangle $P''Q''R''$.

Answer(c) ..... [2]

Permission to reproduce items where third-party owned material protected by copyright is included has been sought and cleared where possible. Every reasonable effort has been made by the publisher (UCLES) to trace copyright holders, but if any items requiring clearance have unwittingly been included, the publisher will be pleased to make amends at the earliest possible opportunity.

University of Cambridge International Examinations is part of the Cambridge Assessment Group. Cambridge Assessment is the brand name of University of Cambridge Local Examinations Syndicate (UCLES), which is itself a department of the University of Cambridge.

© UCLES 2012