**Cambridge International Examinations**
Cambridge International General Certificate of Secondary Education

**CHEMISTRY** **0620/11**

Paper 1 Multiple Choice (Core) **October/November 2018**

**45 minutes**

Additional Materials: Multiple Choice Answer Sheet
Soft clean eraser
Soft pencil (type B or HB is recommended)

**READ THESE INSTRUCTIONS FIRST**

Write in soft pencil.
Do not use staples, paper clips, glue or correction fluid.
Write your name, Centre number and candidate number on the Answer Sheet in the spaces provided unless this has been done for you.
DO **NOT** WRITE IN ANY BARCODES.

There are **forty** questions on this paper. Answer **all** questions. For each question there are four possible answers **A**, **B**, **C** and **D**.
Choose the **one** you consider correct and record your choice in **soft pencil** on the separate Answer Sheet.

**Read the instructions on the Answer Sheet very carefully.**

Each correct answer will score one mark. A mark will not be deducted for a wrong answer.
Any rough working should be done in this booklet.
A copy of the Periodic Table is printed on page 16.
Electronic calculators may be used.

bestexamhelp.com

The syllabus is approved for use in England, Wales and Northern Ireland as a Cambridge International Level1/Level 2 Certificate.

This document consists of **16** printed pages.


© UCLES 2018

**1** A beaker containing solid carbon dioxide is placed in a fume cupboard at room temperature. The carbon dioxide becomes gaseous.

Which process describes this change of state?

**A** boiling

**B** condensation

**C** evaporation

**D** sublimation

**2** The pressure of a sample of gas is decreased. The temperature is kept constant.

Which row describes the effects on the particles?

| | movement of particles | collisions between particles |
|---|---|---|
| **A** | slower | occur less often |
| **B** | slower | occur with more force |
| **C** | no change in speed | occur less often |
| **D** | no change in speed | occur with more force |

**3** Which statement about paper chromatography is correct?

**A** A solvent is needed to dissolve the paper.

**B** Paper chromatography separates mixtures of solvents.

**C** The solvent should cover the baseline.

**D** The baseline should be drawn in pencil.

© UCLES 2018

**4**

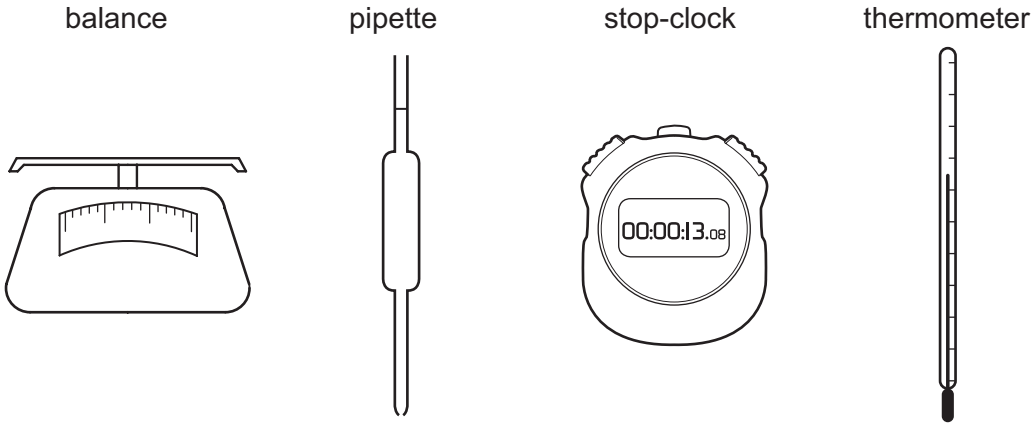

The diagrams show four pieces of laboratory equipment.

Which equipment is essential to find out if dissolving a salt in water is an exothermic process?

| | balance | pipette | stop-clock | thermometer |
|---|---|---|---|---|
| **A** | ✗ | ✗ | ✗ | ✓ |
| **B** | ✓ | ✗ | ✗ | ✓ |
| **C** | ✗ | ✓ | ✗ | ✓ |
| **D** | ✓ | ✗ | ✓ | ✗ |

**5**

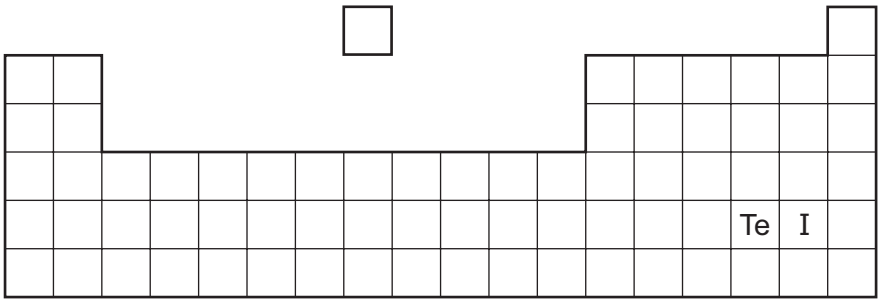

Iodine, I, has a lower relative atomic mass than tellurium, Te, but is placed after it in the Periodic Table.

Which statement explains why iodine is placed after tellurium in the Periodic Table?

**A** Iodine has fewer neutrons than tellurium.

**B** Iodine has fewer protons than tellurium.

**C** Iodine has more neutrons than tellurium.

**D** Iodine has more protons than tellurium.

**6** Substance Q has a high melting point and conducts electricity both when molten and when dissolved in water.

What is Q?

**A** calcium chloride

**B** diamond

**C** iron

**D** silver chloride

**7** Elements X and Y form an ionic compound, XY.

In which group of the Periodic Table is X found and how is the bond between X and Y formed?

| | group in which X is found | how the bond between X and Y is formed |
|---|---|---|
| **A** | I | by X gaining one electron from Y |
| **B** | I | by X transferring one electron to Y |
| **C** | VII | by X sharing electrons with Y |
| **D** | VII | by X transferring one electron to Y |

**8**

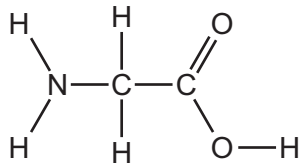

The structure of glycine is shown.

Which row is correct?

| | formula of glycine | number of different elements in glycine |
|---|---|---|
| **A** | $CH_5O_2N$ | 10 |
| **B** | $C_2H_5O_2N$ | 4 |
| **C** | $C_2H_5O_2N$ | 10 |
| **D** | $H_2NCHCOOH$ | 4 |

© UCLES 2018

**9** Calcium phosphate forms when calcium chloride and sodium phosphate solutions react together.

$$x\,CaCl_2 + y\,Na_3PO_4 \rightarrow 2Ca_3(PO_4)_2 + 12NaCl$$

Which values of *x* and *y* balance the equation?

| | *x* | *y* |
|---|---|---|
| **A** | 2 | 2 |
| **B** | 3 | 4 |
| **C** | 6 | 3 |
| **D** | 6 | 4 |

**10** During the electrolysis of concentrated aqueous sodium chloride, chlorine gas is produced at the positive electrode.

What happens at the negative electrode and to the solution?

| | product at the negative electrode | the solution becomes |
|---|---|---|
| **A** | hydrogen | acidic |
| **B** | hydrogen | alkaline |
| **C** | sodium | acidic |
| **D** | sodium | alkaline |

**11**

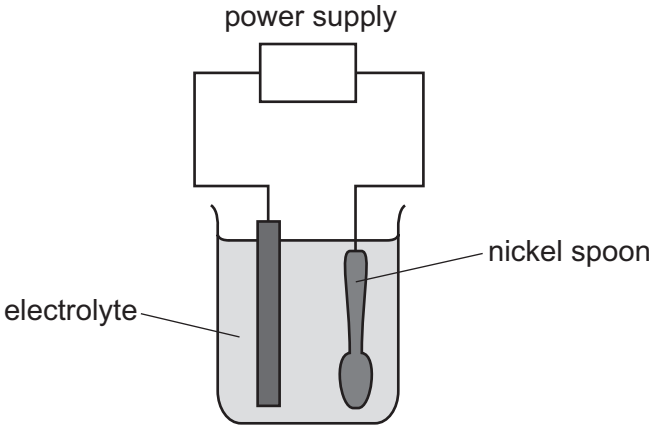

The diagram shows an experiment to electroplate a nickel spoon with silver.

Which row correctly describes the positive electrode, the negative electrode and the electrolyte?

| | positive electrode | negative electrode | electrolyte |
|---|---|---|---|
| **A** | nickel spoon | pure nickel | silver nitrate solution |
| **B** | nickel spoon | pure silver | nickel nitrate solution |
| **C** | pure nickel | nickel spoon | silver nitrate solution |
| **D** | pure silver | nickel spoon | silver nitrate solution |

**12** Which substance does **not** use oxygen to produce heat energy?

**A** coal

**B** hydrogen

**C** natural gas

**D** uranium

© UCLES 2018

**13**

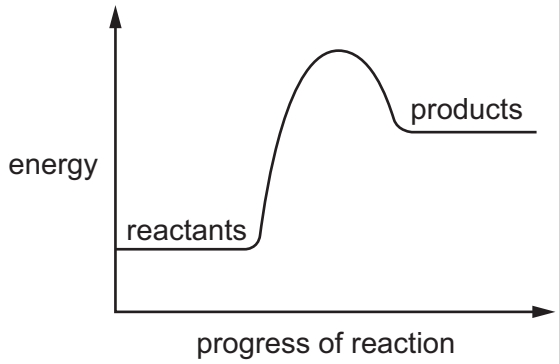

An energy level diagram for a reaction is shown.

Which statement about the reaction is correct?

**A** Heat is released.

**B** It is a combustion reaction.

**C** It is an endothermic reaction.

**D** The temperature increases.

**14** Two reactions are done.

1 Hydrated cobalt(II) chloride is heated. It changes colour.

2 Water is added to the product of reaction 1. It becomes hotter. The original colour is produced.

Which types of reaction have occurred in reactions 1 and 2?

| | endothermic | exothermic | neutralisation | reversible |
|---|---|---|---|---|
| **A** | ✓ | ✓ | ✓ | ✓ |
| **B** | ✓ | ✓ | ✓ | ✗ |
| **C** | ✓ | ✓ | ✗ | ✓ |
| **D** | ✓ | ✗ | ✗ | ✓ |

**15** Which equation shows reduction of an iron compound?

**A** $4Fe + 3O_2 \rightarrow 2Fe_2O_3$

**B** $Fe + 2HCl \rightarrow FeCl_2 + H_2$

**C** $4FeO + O_2 \rightarrow 2Fe_2O_3$

**D** $Fe_2O_3 + 3CO \rightarrow 2Fe + 3CO_2$

**16** Calcium carbonate reacts with dilute hydrochloric acid to make carbon dioxide gas. Graph X shows the results of this experiment.

The particle size of the calcium carbonate is increased and the experiment is repeated. All other conditions are kept the same. Graph Y shows the results of this experiment.

Which diagram is correct for the two experiments?

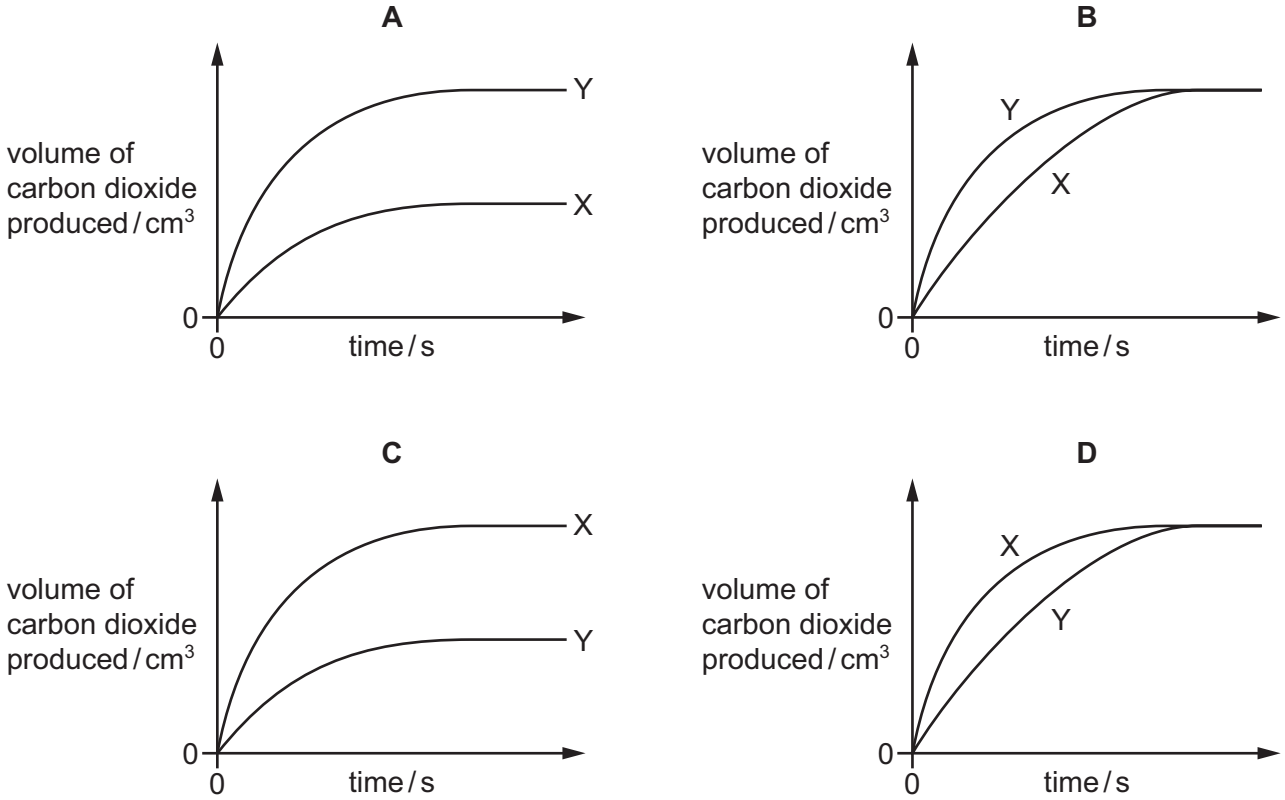


**17**

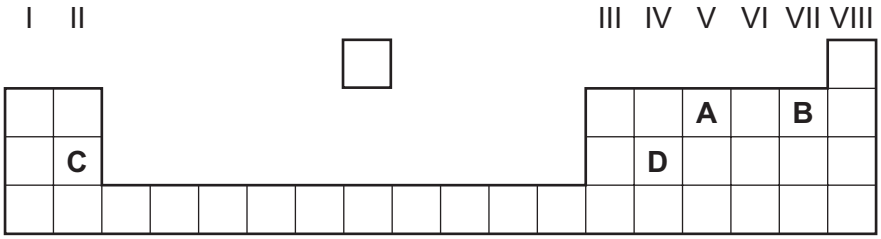

Part of the Periodic Table is shown.

Which element forms an oxide that reacts with dilute acid to form a salt and water?

**18** An excess of substance Z is added to some spilt acid.

The solution produced as a result is neutral.

What is Z?

**A** aqueous ammonia

**B** aqueous sodium hydroxide

**C** calcium carbonate

**D** water

**19** Aqueous sodium hydroxide is added to solid Q in a test-tube.

A gas is produced which turns damp red litmus blue.

What is Q?

**A** aluminium

**B** ammonia

**C** ammonium chloride

**D** sodium nitrate

**20** Potassium hydroxide is a base.

Which statement describes a reaction of potassium hydroxide?

**A** Chlorine is formed when it is heated with ammonium chloride.

**B** It turns Universal Indicator green.

**C** It reacts with an acid to produce a salt and water.

**D** It turns methyl orange red.

**21** Which statement about the Periodic Table is **not** correct?

**A** It can be used to find the atomic number of an element.

**B** It can be used to find the physical state of an element.

**C** It can be used to find the symbol of an element.

**D** It can be used to predict the properties of an element.

**22** Elements in Group I of the Periodic Table react with water.

Which row describes the products made in the reaction and the trend in reactivity of the elements?

| | products | trend in reactivity |
|---|---|---|
| **A** | metal hydroxide and hydrogen | less reactive down the group |
| **B** | metal hydroxide and hydrogen | more reactive down the group |
| **C** | metal oxide and hydrogen | less reactive down the group |
| **D** | metal oxide and hydrogen | more reactive down the group |

**23** The equation shows the reaction between a halogen and aqueous bromide ions.

$$X_2 + 2Br^- \rightarrow 2X^- + Br_2$$

.....1..... .....2..... .....3.....

Which words complete gaps 1, 2 and 3?

| | 1 | 2 | 3 |
|---|---|---|---|
| **A** | chlorine | brown | colourless |
| **B** | chlorine | colourless | brown |
| **C** | iodine | brown | colourless |
| **D** | iodine | colourless | brown |

**24** An inert gas R is used to fill weather balloons.

Which descriptions of R are correct?

| | number of outer shell electrons in atoms of R | structure of gas R |
|---|---|---|
| **A** | 2 | diatomic molecules |
| **B** | 2 | single atoms |
| **C** | 8 | diatomic molecules |
| **D** | 8 | single atoms |

**25** Metal X reacts with steam but not with cold water.

What is X?

**A** calcium

**B** copper

**C** sodium

**D** zinc

**26** Which process is used to extract aluminium from bauxite?

**A** heating bauxite in air

**B** heating bauxite with carbon

**C** heating bauxite with hydrogen

**D** passing electricity through purified bauxite

**27** Which row shows uses of the metals listed?

| | aluminium | copper | mild steel |
|---|---|---|---|
| **A** | aircraft manufacture | food containers | cutlery |
| **B** | cutlery | electrical wiring | chemical plant |
| **C** | electrical wiring | aircraft manufacture | cooking utensils |
| **D** | food containers | cooking utensils | car bodies |

**28** Argon is a noble gas used to fill light bulbs.

What is the approximate percentage of argon in air?

**A** 1% **B** 20% **C** 79% **D** 99%

**29**

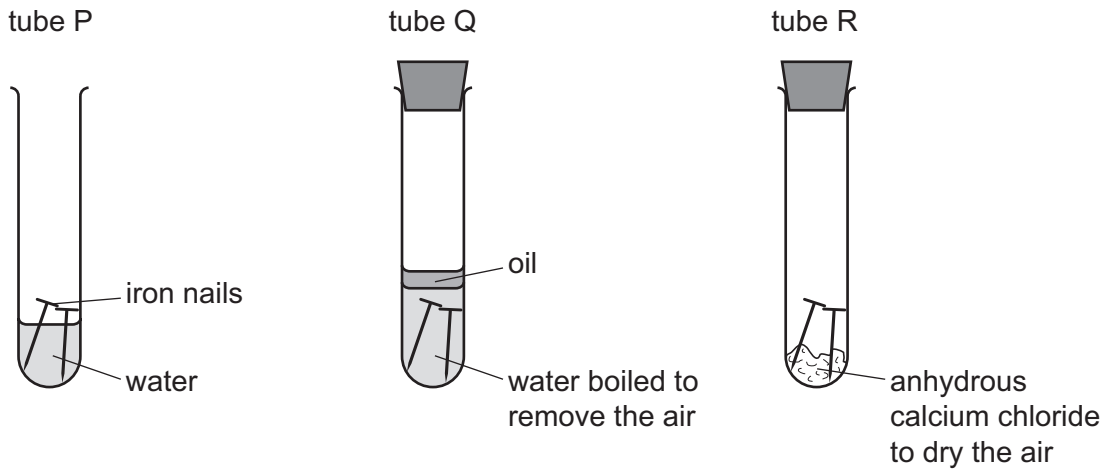

The diagrams show experiments involving the rusting of iron.

A student predicted the following results.

1 In tube P, the iron nails rust.

2 In tube Q, the iron nails do not rust.

3 In tube R, the iron nails do not rust.

Which predictions are correct?

**A** 1, 2 and 3 **B** 1 and 2 only **C** 1 and 3 only **D** 2 and 3 only

**30** Which statement about air pollutants is **not** correct?

**A** Carbon monoxide is formed from the complete combustion of petroleum.

**B** Lead compounds are formed from some types of petrol.

**C** Oxides of nitrogen are formed from the combustion reactions inside car engines.

**D** Sulfur dioxide is formed from the combustion of coal.

**31** The table describes three types of water.

| water type | source of water | appearance before treatment | treatment | appearance after treatment |
|---|---|---|---|---|
| P | river | muddy | none | muddy |
| Q | river | muddy | filtration and chlorination | clear |
| R | well | clear | chlorination only | clear |

Which statement is correct?

**A** Only Q and R are suitable for drinking, while P could be used for irrigation.

**B** Only Q and R are suitable for drinking, while P is unsuitable for any purpose.

**C** Only Q is suitable for drinking. R could be used for washing cars and P for irrigation.

**D** P, Q and R are suitable for irrigation and washing cars, but are not suitable for drinking.

**32** Which compound would **not** be used as an important part of a garden fertiliser?

**A** $Ca_3(PO_4)_2$ **B** $KNO_3$ **C** $Mg(OH)_2$ **D** $(NH_4)_2SO_4$

**33** Carbon dioxide and methane both contribute to climate change.

Which process produces both gases?

**A** complete combustion of natural gas

**B** farming cattle

**C** heating calcium carbonate

**D** respiration

**34** Which reaction is endothermic?

**A** $CaCO_3 \rightarrow CaO + CO_2$

**B** $CaO + 2HCl \rightarrow CaCl_2 + H_2O$

**C** $2Ca + O_2 \rightarrow 2CaO$

**D** $Ca + 2HCl \rightarrow CaCl_2 + H_2$

**35** Petroleum is a mixture of different hydrocarbons.

Which process is used to separate the petroleum into groups of similar hydrocarbons?

**A** combustion

**B** cracking

**C** fractional distillation

**D** reduction

**36** Which two compounds are molecules which both contain a double bond?

**A** ethane and ethanoic acid

**B** ethane and ethanol

**C** ethene and ethanoic acid

**D** ethene and ethanol

**37** Which pair of diagrams shows compounds belonging to the same homologous series?

**A**

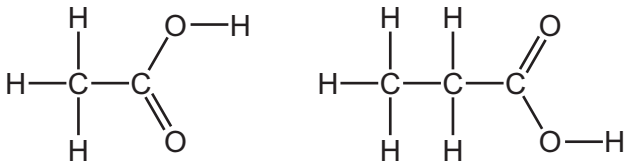

**B**

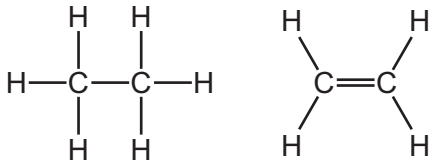

**C**

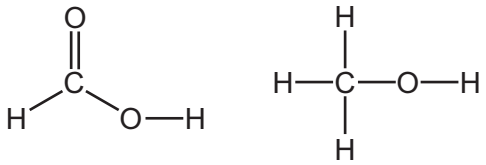

**D**

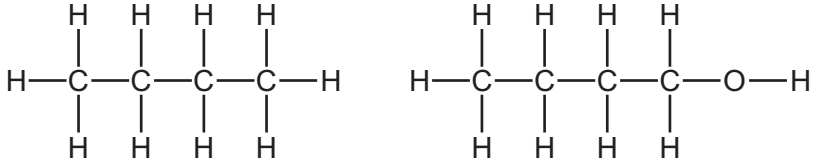

**38** Ethanol can be formed by:

1 fermentation

2 reaction between steam and ethene.

Which of these processes use a catalyst?

| | 1 | 2 |
|---|---|---|
| **A** | ✓ | ✓ |
| **B** | ✓ | ✗ |
| **C** | ✗ | ✓ |
| **D** | ✗ | ✗ |

**39** Which statement about ethanoic acid is correct?

**A** It fizzes with magnesium ribbon.

**B** It forms a salt with hydrochloric acid.

**C** It is a hydrocarbon.

**D** It forms a solution in water with a pH greater than pH 7.

**40** Which statement about *Terylene* is correct?

**A** It is a form of protein.

**B** It is a natural polymer.

**C** It is also called poly(ethene).

**D** It is used to make clothes.

Permission to reproduce items where third-party owned material protected by copyright is included has been sought and cleared where possible. Every reasonable effort has been made by the publisher (UCLES) to trace copyright holders, but if any items requiring clearance have unwittingly been included, the publisher will be pleased to make amends at the earliest possible opportunity.

To avoid the issue of disclosure of answer-related information to candidates, all copyright acknowledgements are reproduced online in the Cambridge International Examinations Copyright Acknowledgements Booklet. This is produced for each series of examinations and is freely available to download at www.cie.org.uk after the live examination series.

Cambridge International Examinations is part of the Cambridge Assessment Group. Cambridge Assessment is the brand name of University of Cambridge Local Examinations Syndicate (UCLES), which is itself a department of the University of Cambridge.

© UCLES 2018

## The Periodic Table of Elements

**Key**

| atomic number |
|---|
| **atomic symbol** |
| name |
| relative atomic mass |

| Group | | | | | | | | | | | | | | | | | |
|---|---|---|---|---|---|---|---|---|---|---|---|---|---|---|---|---|---|
| I | II | | | | | | | | | | | III | IV | V | VI | VII | VIII |
| | | | | | | | 1<br>H<br>hydrogen<br>1 | | | | | | | | | | 2<br>He<br>helium<br>4 |
| 3<br>Li<br>lithium<br>7 | 4<br>Be<br>beryllium<br>9 | | | | | | | | | | | 5<br>B<br>boron<br>11 | 6<br>C<br>carbon<br>12 | 7<br>N<br>nitrogen<br>14 | 8<br>O<br>oxygen<br>16 | 9<br>F<br>fluorine<br>19 | 10<br>Ne<br>neon<br>20 |
| 11<br>Na<br>sodium<br>23 | 12<br>Mg<br>magnesium<br>24 | | | | | | | | | | | 13<br>Al<br>aluminium<br>27 | 14<br>Si<br>silicon<br>28 | 15<br>P<br>phosphorus<br>31 | 16<br>S<br>sulfur<br>32 | 17<br>Cl<br>chlorine<br>35.5 | 18<br>Ar<br>argon<br>40 |
| 19<br>K<br>potassium<br>39 | 20<br>Ca<br>calcium<br>40 | 21<br>Sc<br>scandium<br>45 | 22<br>Ti<br>titanium<br>48 | 23<br>V<br>vanadium<br>51 | 24<br>Cr<br>chromium<br>52 | 25<br>Mn<br>manganese<br>55 | 26<br>Fe<br>iron<br>56 | 27<br>Co<br>cobalt<br>59 | 28<br>Ni<br>nickel<br>59 | 29<br>Cu<br>copper<br>64 | 30<br>Zn<br>zinc<br>65 | 31<br>Ga<br>gallium<br>70 | 32<br>Ge<br>germanium<br>73 | 33<br>As<br>arsenic<br>75 | 34<br>Se<br>selenium<br>79 | 35<br>Br<br>bromine<br>80 | 36<br>Kr<br>krypton<br>84 |
| 37<br>Rb<br>rubidium<br>85 | 38<br>Sr<br>strontium<br>88 | 39<br>Y<br>yttrium<br>89 | 40<br>Zr<br>zirconium<br>91 | 41<br>Nb<br>niobium<br>93 | 42<br>Mo<br>molybdenum<br>96 | 43<br>Tc<br>technetium<br>– | 44<br>Ru<br>ruthenium<br>101 | 45<br>Rh<br>rhodium<br>103 | 46<br>Pd<br>palladium<br>106 | 47<br>Ag<br>silver<br>108 | 48<br>Cd<br>cadmium<br>112 | 49<br>In<br>indium<br>115 | 50<br>Sn<br>tin<br>119 | 51<br>Sb<br>antimony<br>122 | 52<br>Te<br>tellurium<br>128 | 53<br>I<br>iodine<br>127 | 54<br>Xe<br>xenon<br>131 |
| 55<br>Cs<br>caesium<br>133 | 56<br>Ba<br>barium<br>137 | 57–71<br>lanthanoids | 72<br>Hf<br>hafnium<br>178 | 73<br>Ta<br>tantalum<br>181 | 74<br>W<br>tungsten<br>184 | 75<br>Re<br>rhenium<br>186 | 76<br>Os<br>osmium<br>190 | 77<br>Ir<br>iridium<br>192 | 78<br>Pt<br>platinum<br>195 | 79<br>Au<br>gold<br>197 | 80<br>Hg<br>mercury<br>201 | 81<br>Tl<br>thallium<br>204 | 82<br>Pb<br>lead<br>207 | 83<br>Bi<br>bismuth<br>209 | 84<br>Po<br>polonium<br>– | 85<br>At<br>astatine<br>– | 86<br>Rn<br>radon<br>– |
| 87<br>Fr<br>francium<br>– | 88<br>Ra<br>radium<br>– | 89–103<br>actinoids | 104<br>Rf<br>rutherfordium<br>– | 105<br>Db<br>dubnium<br>– | 106<br>Sg<br>seaborgium<br>– | 107<br>Bh<br>bohrium<br>– | 108<br>Hs<br>hassium<br>– | 109<br>Mt<br>meitnerium<br>– | 110<br>Ds<br>darmstadtium<br>– | 111<br>Rg<br>roentgenium<br>– | 112<br>Cn<br>copernicium<br>– | | 114<br>Fl<br>flerovium<br>– | | 116<br>Lv<br>livermorium<br>– | | |

| | | | | | | | | | | | | | | | |
|---|---|---|---|---|---|---|---|---|---|---|---|---|---|---|---|
| lanthanoids | 57<br>La<br>lanthanum<br>139 | 58<br>Ce<br>cerium<br>140 | 59<br>Pr<br>praseodymium<br>141 | 60<br>Nd<br>neodymium<br>144 | 61<br>Pm<br>promethium<br>– | 62<br>Sm<br>samarium<br>150 | 63<br>Eu<br>europium<br>152 | 64<br>Gd<br>gadolinium<br>157 | 65<br>Tb<br>terbium<br>159 | 66<br>Dy<br>dysprosium<br>163 | 67<br>Ho<br>holmium<br>165 | 68<br>Er<br>erbium<br>167 | 69<br>Tm<br>thulium<br>169 | 70<br>Yb<br>ytterbium<br>173 | 71<br>Lu<br>lutetium<br>175 |
| actinoids | 89<br>Ac<br>actinium<br>– | 90<br>Th<br>thorium<br>232 | 91<br>Pa<br>protactinium<br>231 | 92<br>U<br>uranium<br>238 | 93<br>Np<br>neptunium<br>– | 94<br>Pu<br>plutonium<br>– | 95<br>Am<br>americium<br>– | 96<br>Cm<br>curium<br>– | 97<br>Bk<br>berkelium<br>– | 98<br>Cf<br>californium<br>– | 99<br>Es<br>einsteinium<br>– | 100<br>Fm<br>fermium<br>– | 101<br>Md<br>mendelevium<br>– | 102<br>No<br>nobelium<br>– | 103<br>Lr<br>lawrencium<br>– |

The volume of one mole of any gas is 24 $dm^3$ at room temperature and pressure (r.t.p.).

© UCLES 2018