UNIVERSITY OF CAMBRIDGE INTERNATIONAL EXAMINATIONS
International General Certificate of Secondary Education

**CHEMISTRY** **0620/13**

Paper 1 Multiple Choice **October/November 2013**

**45 Minutes**

Additional Materials: Multiple Choice Answer Sheet
Soft clean eraser
Soft pencil (type B or HB is recommended)

**READ THESE INSTRUCTIONS FIRST**

Write in soft pencil.
Do not use staples, paper clips, highlighters, glue or correction fluid.
Write your name, Centre number and candidate number on the Answer Sheet in the spaces provided unless this has been done for you.
DO **NOT** WRITE IN ANY BARCODES.

There are **forty** questions on this paper. Answer **all** questions. For each question there are four possible answers **A**, **B**, **C** and **D**.
Choose the **one** you consider correct and record your choice in **soft pencil** on the separate Answer Sheet.

**Read the instructions on the Answer Sheet very carefully.**

Each correct answer will score one mark. A mark will not be deducted for a wrong answer.
Any rough working should be done in this booklet.
A copy of the Periodic Table is printed on page 20.
Electronic calculators may be used.

bestexamhelp.com

This document consists of **19** printed pages and **1** blank page.


© UCLES 2013

**1**

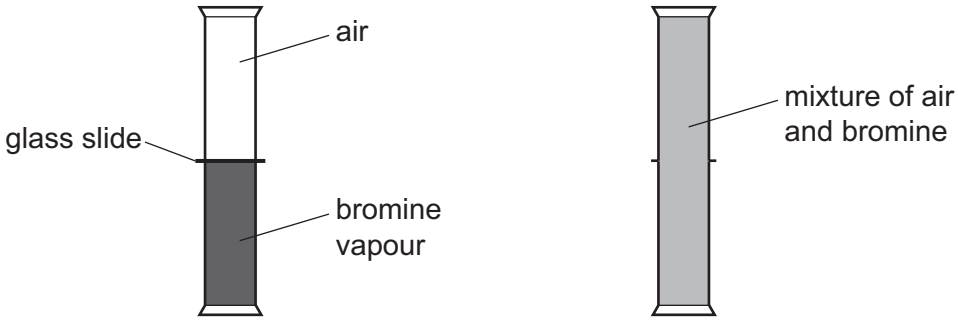

diagram 1 diagram 2

A gas jar of bromine vapour and a gas jar of air are set up as shown in diagram 1.

The glass slide is removed. Diagram 2 shows the appearance of the gas jars after one hour.

Which statement explains why the bromine and air mix together?

**A** Bromine is denser than air.

**B** Bromine is lighter than air.

**C** Bromine molecules moved upwards and molecules in air moved downwards.

**D** Molecules in bromine and air moved randomly.

**2**

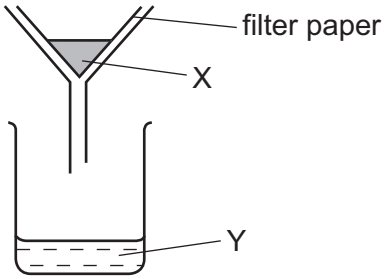

The diagram shows a method for separating a substance that contains X and Y.

Which types of substance can be separated as shown?

**A** compounds

**B** elements

**C** mixtures

**D** molecules

**3**

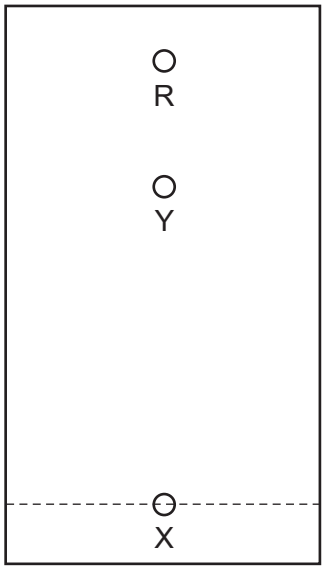

diagram 1

Diagram 1 shows the paper chromatogram of substance X.

Diagram 2 shows the cooling curve for substance Y.

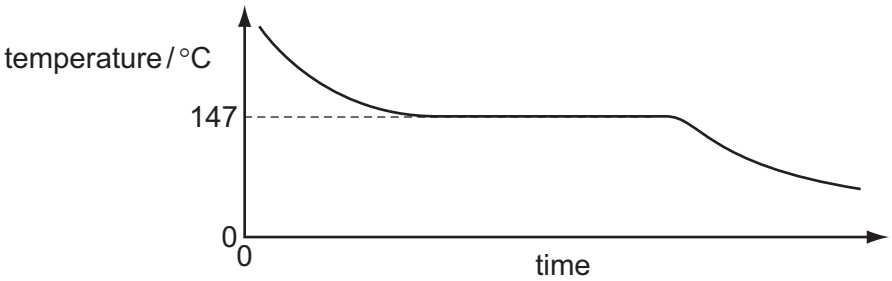


diagram 2

Which statement about X and Y is correct?

**A** X is a mixture and Y is a pure substance.

**B** X is a pure substance and Y is a mixture.

**C** X and Y are mixtures.

**D** X and Y are pure substances.

**4** The atomic structures of four atoms are shown.

| atom | number of neutrons | number of protons | number of electrons |
|---|---|---|---|
| W | 6 | 6 | 6 |
| X | 7 | 7 | 7 |
| Y | 8 | 6 | 6 |
| Z | 8 | 8 | 8 |

Which pair of atoms are isotopes?

**A** W and X **B** W and Y **C** X and Y **D** Y and Z

**5**

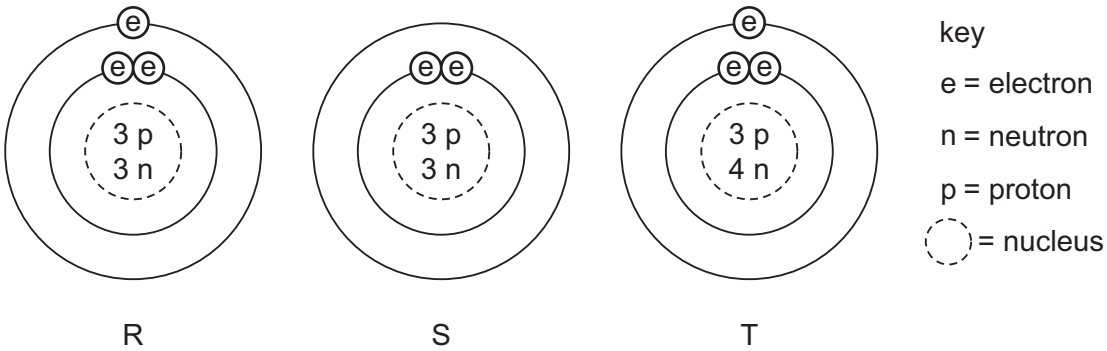

The diagram shows the structure of three particles, R, S and T.

Which row describes these particles?

| | ions | isotopes |
|---|---|---|
| **A** | R | S and T |
| **B** | R and S | T |
| **C** | S | R and T |
| **D** | T | R and S |

**6** Which statement about the bonding in a molecule of water is **not** correct?

**A** Both hydrogen and oxygen have a noble gas configuration of electrons.

**B** Each hydrogen shares its one electron with oxygen.

**C** Oxygen shares one of its own electrons with each hydrogen.

**D** Oxygen shares two of its own electrons with each hydrogen.

**7**

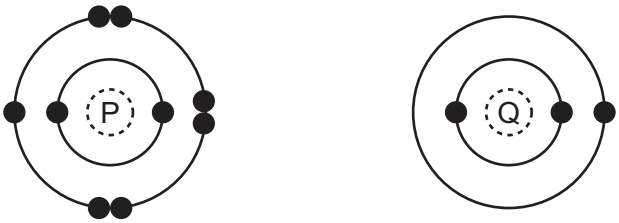

The electronic structures of atoms P and Q are shown.

P and Q react to form an ionic compound.

What is the formula of the compound?

**A** $Q_7P$ **B** QP **C** $QP_3$ **D** $QP_7$

**8**

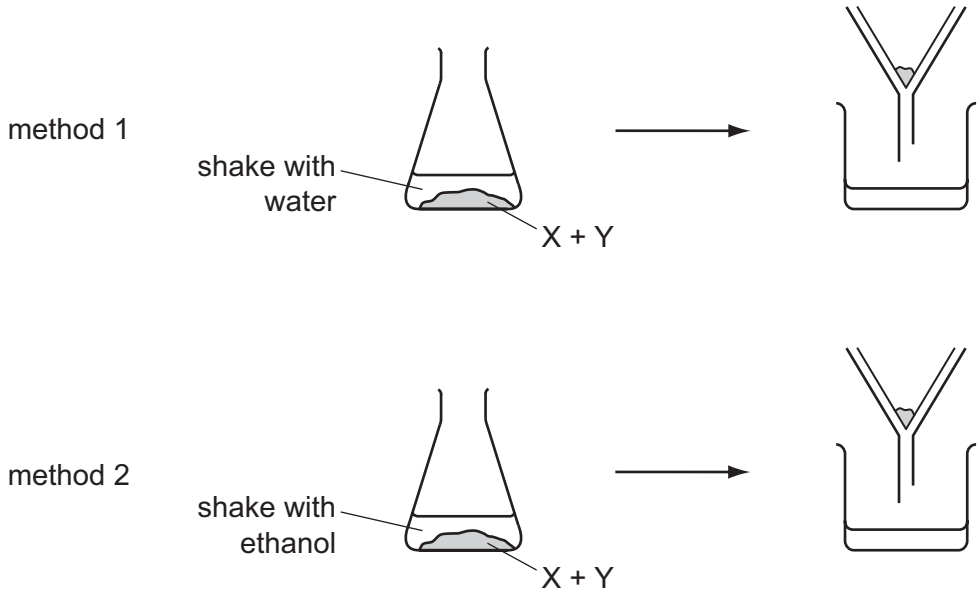

A solid mixture contains an ionic salt, X, and a covalent organic compound, Y.

Two students suggest methods of separating the mixture as shown.

Which methods of separation are likely to work?

| | 1 | 2 |
|---|---|---|
| **A** | ✓ | ✓ |
| **B** | ✓ | ✗ |
| **C** | ✗ | ✓ |
| **D** | ✗ | ✗ |

**9** Which relative molecular mass, $M_r$, is **not** correct for the molecule given?

| | molecule | $M_r$ |
|---|---|---|
| **A** | ammonia, $NH_3$ | 17 |
| **B** | carbon dioxide, $CO_2$ | 44 |
| **C** | methane, $CH_4$ | 16 |
| **D** | oxygen, $O_2$ | 16 |

**10**

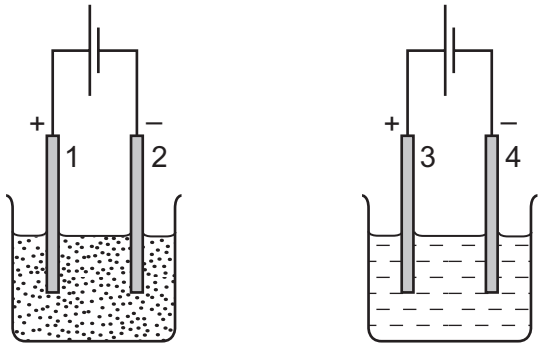

Two electrolysis experiments were carried out as shown in the diagram below.

The graphite electrodes are labelled 1-4.

molten sodium chloride

concentrated aqueous sodium chloride

Which row describes the products at the electrodes in these experiments?

| | electrode 1 | electrode 2 | electrode 3 | electrode 4 |
|---|---|---|---|---|
| **A** | chlorine | hydrogen | chlorine | hydrogen |
| **B** | chlorine | sodium | chlorine | hydrogen |
| **C** | chlorine | sodium | hydrogen | chlorine |
| **D** | sodium | chlorine | sodium | chlorine |

© UCLES 2013

**11** One molten compound and two aqueous solutions were electrolysed.

The table gives the compounds electrolysed and the electrodes used.

| | substance electrolysed | electrodes |
|---|---|---|
| 1 | concentrated hydrochloric acid | carbon |
| 2 | concentrated sodium chloride | platinum |
| 3 | molten lead bromide | platinum |

In which experiments is a gas evolved at the cathode?

**A** 1, 2 and 3 **B** 1 and 2 only **C** 1 only **D** 3 only

**12** When ammonium nitrate is added to water the temperature of the water decreases.

The ammonium nitrate can be recovered by evaporating the water added.

Which explains these observations?

**A** The ammonium nitrate dissolves in the water and the process is endothermic.

**B** The ammonium nitrate reacts with the water and the process is endothermic.

**C** The ammonium nitrate dissolves in the water and the process is exothermic.

**D** The ammonium nitrate reacts with the water and the process is exothermic.

**13** Which substance could **not** be used as a fuel to heat water in a boiler?

**A** ethanol

**B** hydrogen

**C** methane

**D** oxygen

**14** Which substance is not a fossil fuel?

**A** coal **B** kerosene **C** gasoline **D** wood

**15**

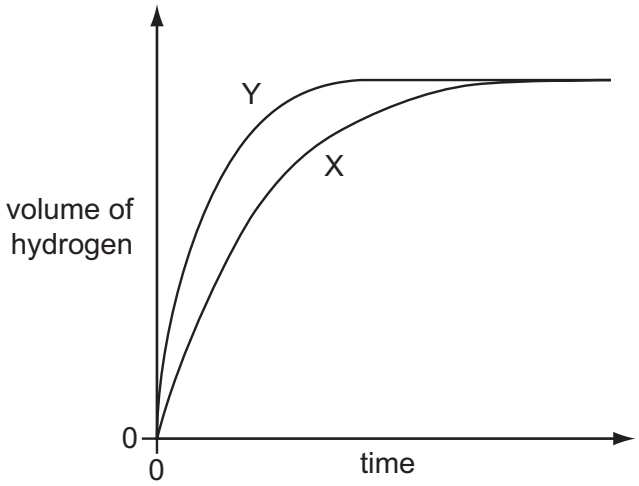

A student investigates the rate of reaction between zinc and an excess of sulfuric acid.

The graph shows the results of two experiments, X and Y.

Which change explains the difference between X and Y?

**A** A catalyst is added in Y.

**B** A lower temperature is used in Y.

**C** Larger pieces of zinc are used in Y.

**D** Less concentrated acid is used in Y.

**16** When green iron(II) sulfate is heated, it turns white and a colourless liquid is produced. When the liquid is put back into the white solid it changes back to green.

What type of reaction takes place and what is the name of the liquid?

| | type of reaction | name of liquid |
|---|---|---|
| **A** | redox | sulfuric acid |
| **B** | redox | water |
| **C** | reversible | sulfuric acid |
| **D** | reversible | water |

**17** The reactions shown may occur in the air during a thunder storm.

$N_2 + O_2 \rightarrow 2NO$

$2NO + O_2 \rightarrow 2NO_2$

$NO + O_3 \rightarrow NO_2 + O_2$

Which row shows what happens to the reactant molecules in each of these reactions?

| | $N_2$ | NO | $O_3$ |
|---|---|---|---|
| **A** | oxidised | oxidised | oxidised |
| **B** | oxidised | oxidised | reduced |
| **C** | reduced | reduced | oxidised |
| **D** | reduced | reduced | reduced |

**18** Which are properties of an acid?

1 reacts with ammonium sulfate to form ammonia

2 turns red litmus blue

| | 1 | 2 |
|---|---|---|
| **A** | ✓ | ✓ |
| **B** | ✓ | ✗ |
| **C** | ✗ | ✓ |
| **D** | ✗ | ✗ |

**19** Which of the following are properties of the oxides of non-metals?

| | property 1 | property 2 |
|---|---|---|
| **A** | acidic | covalent |
| **B** | acidic | ionic |
| **C** | basic | covalent |
| **D** | basic | ionic |

**20** The cations shown are identified by the colour of the precipitates formed when an excess of an aqueous solution of X is added.

| cations present | effect of adding an excess of aqueous X |
|---|---|
| iron(II) ($Fe^{2+}$) | green precipitate |
| copper(II) ($Cu^{2+}$) | light blue precipitate |
| iron(III) ($Fe^{3+}$) | red-brown precipitate |

What is X?

**A** ammonia

**B** limewater

**C** silver nitrate

**D** sodium hydroxide

**21** Calcium, on the left of Period 4 of the Periodic Table, is more metallic than bromine on the right of this period.

Why is this?

Calcium has

**A** fewer electrons.

**B** fewer protons.

**C** fewer full shells of electrons.

**D** fewer outer shell electrons.

**22** The diagrams show the labels of four bottles.

Which label is **not** correct?

| **A** | **B** | **C** | **D** |
|---|---|---|---|
| Bromine<br>$Br_2$<br><br>Harmful liquid.<br>Do not spill. | Iodine<br>$I_2$<br><br>Danger<br>Avoid breathing vapour from the solid. | Potassium<br>K<br><br>Danger<br>Store under water. | Sodium<br>Na<br><br>Danger<br>Store under oil. |

**23**

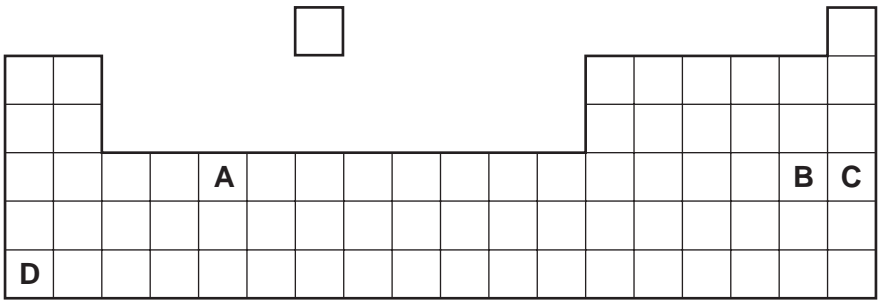

An element has a melting point of 1084 °C and a density of 8.93 g / cm$^3$. It's oxide can be used as a catalyst.

In which position in the Periodic Table is the element found?

**24**

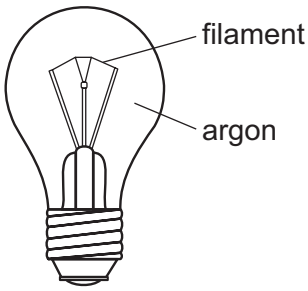

The diagram shows a light bulb.

Why is argon used instead of air in the light bulb?

**A** Argon is a good conductor of electricity.

**B** Argon is more reactive than air.

**C** The filament glows more brightly.

**D** The filament does not react with the argon.

**25** Duralumin is an alloy. It contains aluminium, copper and magnesium.

It has many uses including the manufacture of cooking utensils and ships.

Which statement about duralumin and its properties is correct?

**A** It is a good conductor of electricity.

**B** It is brittle.

**C** It is soluble in water.

**D** The aluminium, copper and magnesium are chemically combined.

**26** The list gives the order of some metals (and hydrogen) in the reactivity series.

Metal X is also included:

| | |
|---|---|
| Most reactive | K |
| | Mg |
| | Zn |
| | (H) |
| | X |
| Least reactive | Cu |

Which row correctly shows the properties of metal X?

| | reacts with dilute acids | oxide reduced by carbon |
|---|---|---|
| **A** | no | no |
| **B** | no | yes |
| **C** | yes | no |
| **D** | yes | yes |

**27**

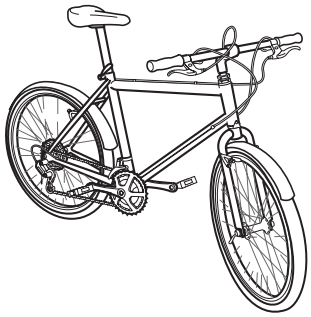

A new bicycle is being developed.
Two different materials are used in its construction, both of which must be corrosion resistant.

Which two metals could be used?

**A** aluminium and mild steel

**B** aluminium and stainless steel

**C** mild steel and pure iron

**D** pure iron and stainless steel

**28**

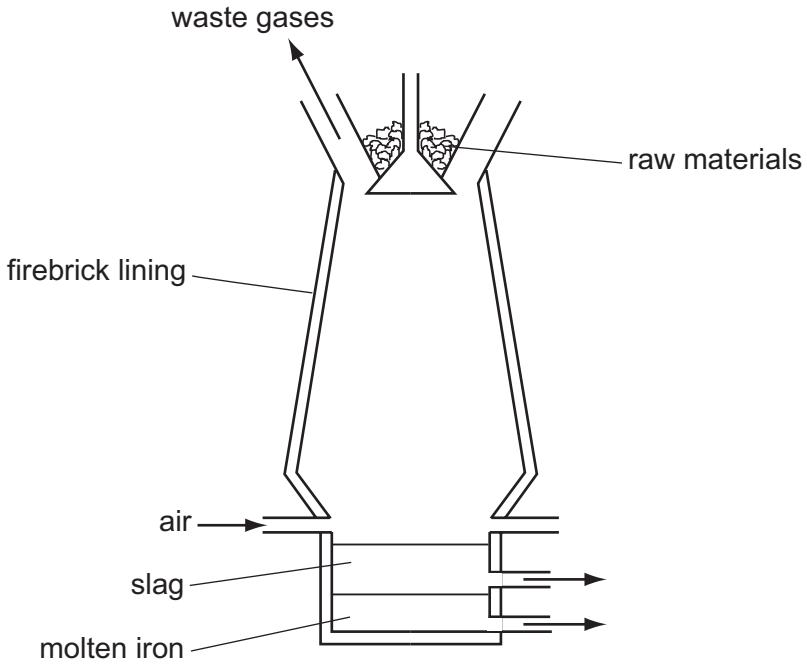

Iron is extracted from hematite in the Blast Furnace.

The hematite contains silica as an impurity.

What reacts with this impurity to remove it?

**A** calcium oxide

**B** carbon

**C** carbon dioxide

**D** oxygen

**29** In which process is carbon dioxide **not** formed?

**A** burning of natural gas

**B** fermentation

**C** heating lime

**D** respiration

**30** Carbon dioxide is produced when

X reacts with ethanol.

Y reacts with sodium carbonate.

What are X and Y?

| | X | Y |
|---|---|---|
| **A** | $H_2$ | $HCl$ |
| **B** | $H_2$ | NaOH |
| **C** | $O_2$ | $HCl$ |
| **D** | $O_2$ | NaOH |

**31** A sample of fertiliser is tested by warming it with aqueous sodium hydroxide.

A colourless gas is produced which turns red litmus paper blue.

Which element, essential for plant growth, must be present?

**A** nitrogen

**B** phosphorus

**C** potassium

**D** sulfur

**32** Iron rusts. This process involves the ……1…… of iron. Rusting can be prevented by covering the iron with grease or paint which stops ……2…… from reaching the surface of the iron.

Which words correctly complete gaps 1 and 2?

| | 1 | 2 |
|---|---|---|
| **A** | oxidation | nitrogen |
| **B** | oxidation | oxygen |
| **C** | reduction | nitrogen |
| **D** | reduction | oxygen |

© UCLES 2013

**33** Oxides of nitrogen are given out from car exhausts.

Which row best shows why oxides of nitrogen are unwanted?

| | acidic | toxic |
|---|---|---|
| **A** | no | no |
| **B** | no | yes |
| **C** | yes | no |
| **D** | yes | yes |

**34** Water is treated at a water works to make it fit to drink.

What is present in the water when it leaves the waterworks?

**A** bacteria only

**B** bacteria and insoluble substances

**C** chlorine only

**D** chlorine and soluble substances

**35**

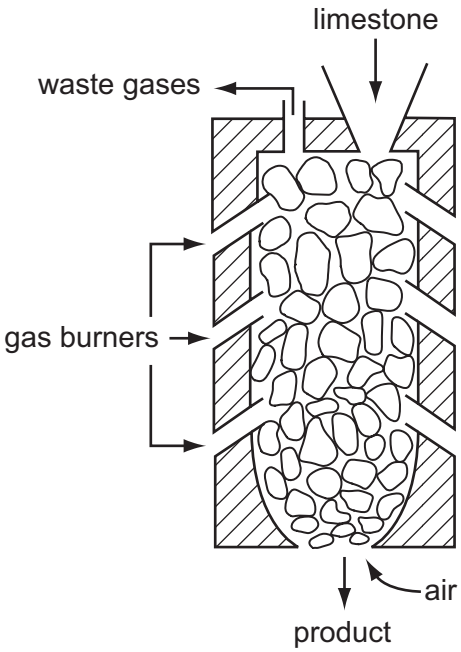

The diagram shows a kiln used to heat limestone.

What is the product and what waste gas is formed?

| | product | waste gas |
|---|---|---|
| **A** | lime, CaO | carbon monoxide |
| **B** | lime, CaO | carbon dioxide |
| **C** | slaked lime, $Ca(OH)_2$ | carbon monoxide |
| **D** | slaked lime, $Ca(OH)_2$ | carbon dioxide |

**36** Molecule X is both an alkene and a carboxylic acid.

Which row describes X?

| | saturated | –COOH present |
|---|---|---|
| **A** | no | no |
| **B** | no | yes |
| **C** | yes | no |
| **D** | yes | yes |

**37** Which hydrocarbon reacts with steam to produce ethanol?

**A** $C_2H_4$ **B** $C_2H_6$ **C** $C_3H_6$ **D** $C_3H_8$

**38** Petroleum is a mixture of different hydrocarbons.

Which process is used to separate the petroleum into groups of similar hydrocarbons?

**A** combustion

**B** cracking

**C** fractional distillation

**D** reduction

**39** Which row represents compounds in the same homologous series?

**A**

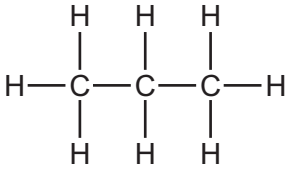

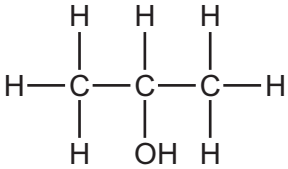

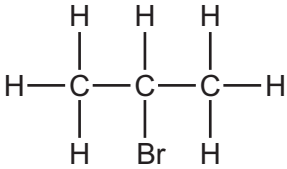

**B**

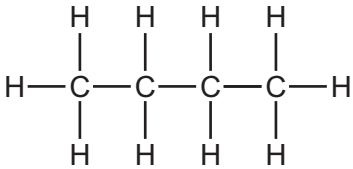

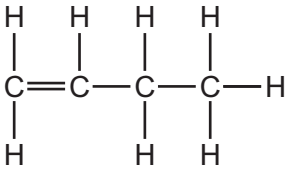

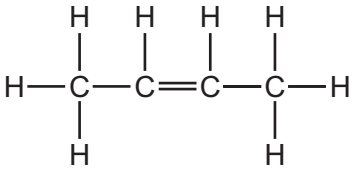

**C**

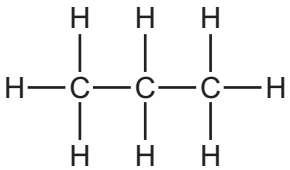

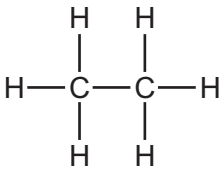

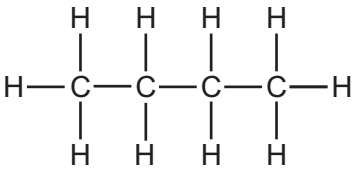

**D**

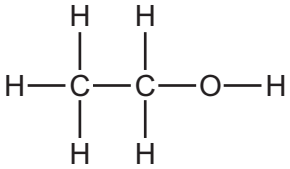

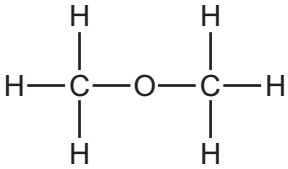

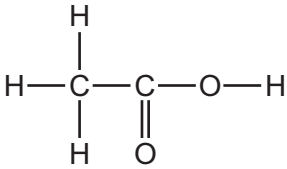

**40**

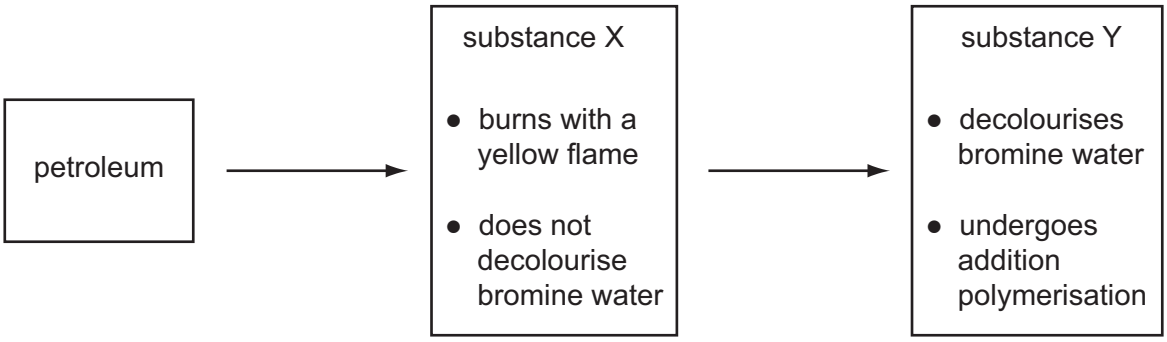

The diagram shows a flow diagram.

Which type of organic compounds are X and Y?

| | substance X | substance Y |
|---|---|---|
| **A** | alcohol | alkane |
| **B** | alkane | alkene |
| **C** | alkene | alkane |
| **D** | alkane | alcohol |

**BLANK PAGE**

## DATA SHEET
## The Periodic Table of the Elements

| Group I | Group II | | | | | | | | | | | Group III | Group IV | Group V | Group VI | Group VII | Group 0 |
|---|---|---|---|---|---|---|---|---|---|---|---|---|---|---|---|---|---|
| | | | | | | | 1 **H** Hydrogen 1 | | | | | | | | | | 4 **He** Helium 2 |
| 7 **Li** Lithium 3 | 9 **Be** Beryllium 4 | | | | | | | | | | | 11 **B** Boron 5 | 12 **C** Carbon 6 | 14 **N** Nitrogen 7 | 16 **O** Oxygen 8 | 19 **F** Fluorine 9 | 20 **Ne** Neon 10 |
| 23 **Na** Sodium 11 | 24 **Mg** Magnesium 12 | | | | | | | | | | | 27 **Al** Aluminium 13 | 28 **Si** Silicon 14 | 31 **P** Phosphorus 15 | 32 **S** Sulfur 16 | 35.5 **Cl** Chlorine 17 | 40 **Ar** Argon 18 |
| 39 **K** Potassium 19 | 40 **Ca** Calcium 20 | 45 **Sc** Scandium 21 | 48 **Ti** Titanium 22 | 51 **V** Vanadium 23 | 52 **Cr** Chromium 24 | 55 **Mn** Manganese 25 | 56 **Fe** Iron 26 | 59 **Co** Cobalt 27 | 59 **Ni** Nickel 28 | 64 **Cu** Copper 29 | 65 **Zn** Zinc 30 | 70 **Ga** Gallium 31 | 73 **Ge** Germanium 32 | 75 **As** Arsenic 33 | 79 **Se** Selenium 34 | 80 **Br** Bromine 35 | 84 **Kr** Krypton 36 |
| 85 **Rb** Rubidium 37 | 88 **Sr** Strontium 38 | 89 **Y** Yttrium 39 | 91 **Zr** Zirconium 40 | 93 **Nb** Niobium 41 | 96 **Mo** Molybdenum 42 | **Tc** Technetium 43 | 101 **Ru** Ruthenium 44 | 103 **Rh** Rhodium 45 | 106 **Pd** Palladium 46 | 108 **Ag** Silver 47 | 112 **Cd** Cadmium 48 | 115 **In** Indium 49 | 119 **Sn** Tin 50 | 122 **Sb** Antimony 51 | 128 **Te** Tellurium 52 | 127 **I** Iodine 53 | 131 **Xe** Xenon 54 |
| 133 **Cs** Caesium 55 | 137 **Ba** Barium 56 | 139 **La** Lanthanum 57 * | 178 **Hf** Hafnium 72 | 181 **Ta** Tantalum 73 | 184 **W** Tungsten 74 | 186 **Re** Rhenium 75 | 190 **Os** Osmium 76 | 192 **Ir** Iridium 77 | 195 **Pt** Platinum 78 | 197 **Au** Gold 79 | 201 **Hg** Mercury 80 | 204 **Tl** Thallium 81 | 207 **Pb** Lead 82 | 209 **Bi** Bismuth 83 | **Po** Polonium 84 | **At** Astatine 85 | **Rn** Radon 86 |
| **Fr** Francium 87 | 226 **Ra** Radium 88 | 227 **Ac** Actinium 89 † | | | | | | | | | | | | | | | |

| | | | | | | | | | | | | | |
|---|---|---|---|---|---|---|---|---|---|---|---|---|---|
| 140 **Ce** Cerium 58 | 141 **Pr** Praseodymium 59 | 144 **Nd** Neodymium 60 | **Pm** Promethium 61 | 150 **Sm** Samarium 62 | 152 **Eu** Europium 63 | 157 **Gd** Gadolinium 64 | 159 **Tb** Terbium 65 | 162 **Dy** Dysprosium 66 | 165 **Ho** Holmium 67 | 167 **Er** Erbium 68 | 169 **Tm** Thulium 69 | 173 **Yb** Ytterbium 70 | 175 **Lu** Lutetium 71 |
| 232 **Th** Thorium 90 | **Pa** Protactinium 91 | 238 **U** Uranium 92 | **Np** Neptunium 93 | **Pu** Plutonium 94 | **Am** Americium 95 | **Cm** Curium 96 | **Bk** Berkelium 97 | **Cf** Californium 98 | **Es** Einsteinium 99 | **Fm** Fermium 100 | **Md** Mendelevium 101 | **No** Nobelium 102 | **Lr** Lawrencium 103 |

*58-71 Lanthanoid series
†90-103 Actinoid series

Key

| a | a = relative atomic mass |
|---|---|
| **X** | **X** = atomic symbol |
| b | b = proton (atomic) number |

The volume of one mole of any gas is 24 $dm^3$ at room temperature and pressure (r.t.p.).

Permission to reproduce items where third-party owned material protected by copyright is included has been sought and cleared where possible. Every reasonable effort has been made by the publisher (UCLES) to trace copyright holders, but if any items requiring clearance have unwittingly been included, the publisher will be pleased to make amends at the earliest possible opportunity.

Cambridge International Examinations is part of the Cambridge Assessment Group. Cambridge Assessment is the brand name of University of Cambridge Local Examinations Syndicate (UCLES), which is itself a department of the University of Cambridge.

© UCLES 2013